Building Brick Towers

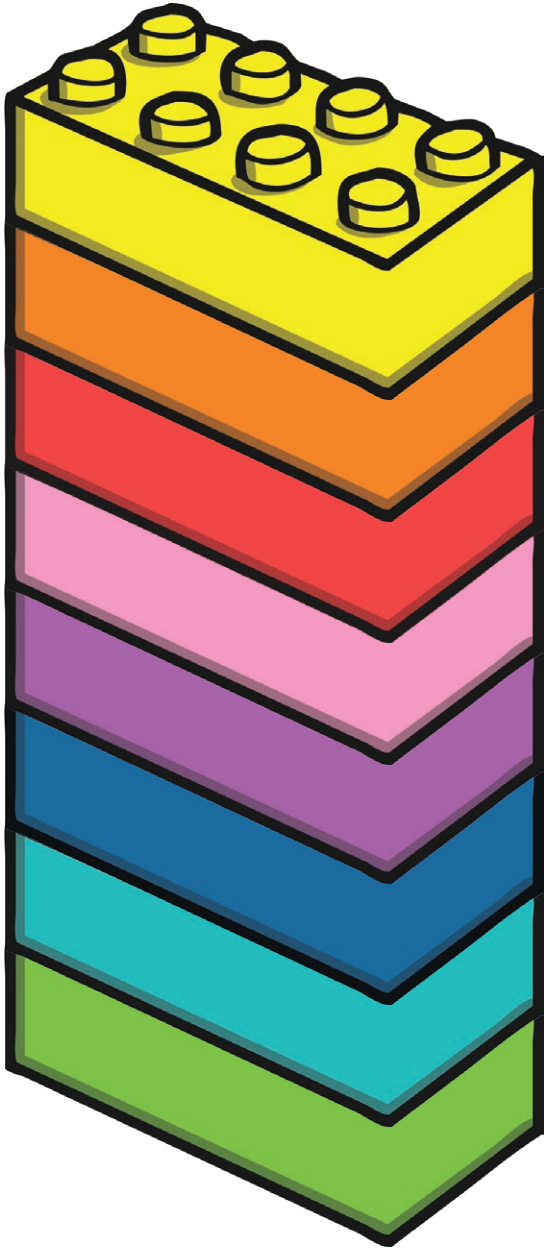

The children have some new building bricks. They are using the bricks to build towers.

Look carefully at the towers the children have built. How many bricks are in each tower? Which tower is the tallest? What is the difference between the number of bricks in each tower?

You could use some building bricks to help you work out the difference between the number of bricks the children use to build their towers.

Then, you could try building your own tower. What is the difference between the number of bricks you use and the number of bricks your friend uses to build their tower?

twinkl visit twinkl.com

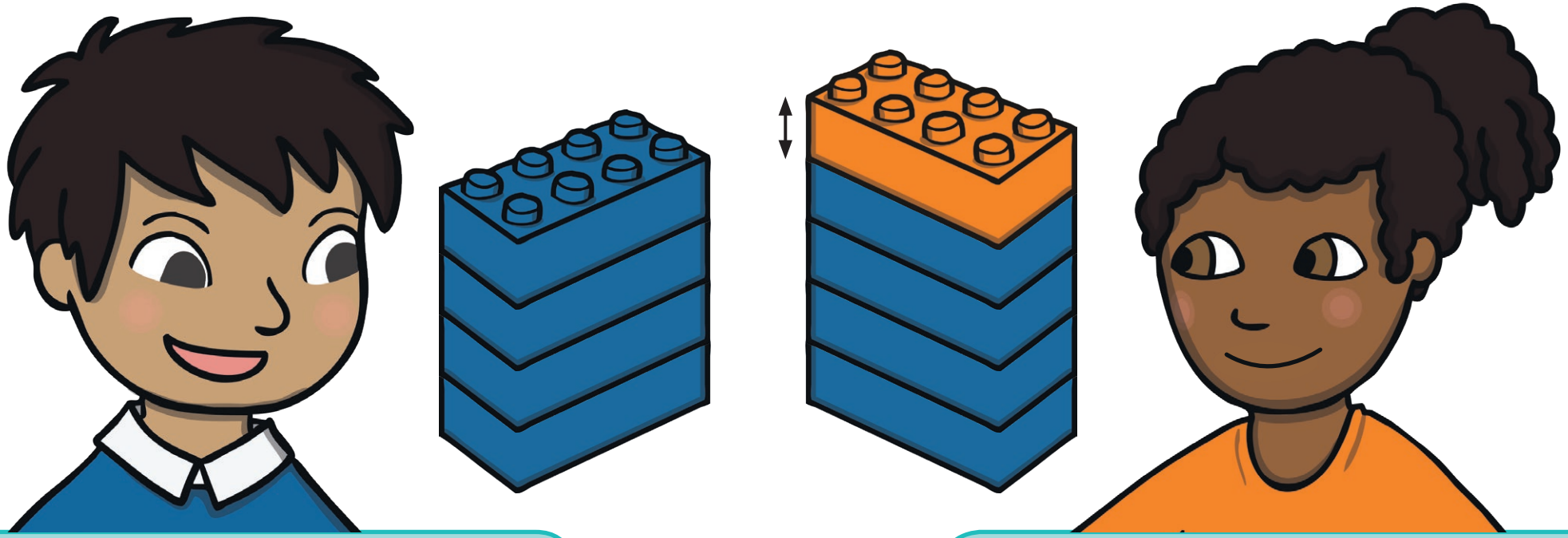

Dylan and Bisma have used building bricks to build two towers.

Which tower is taller?

What is the difference between the number of bricks in each tower?

twinkl visit twinkl.com

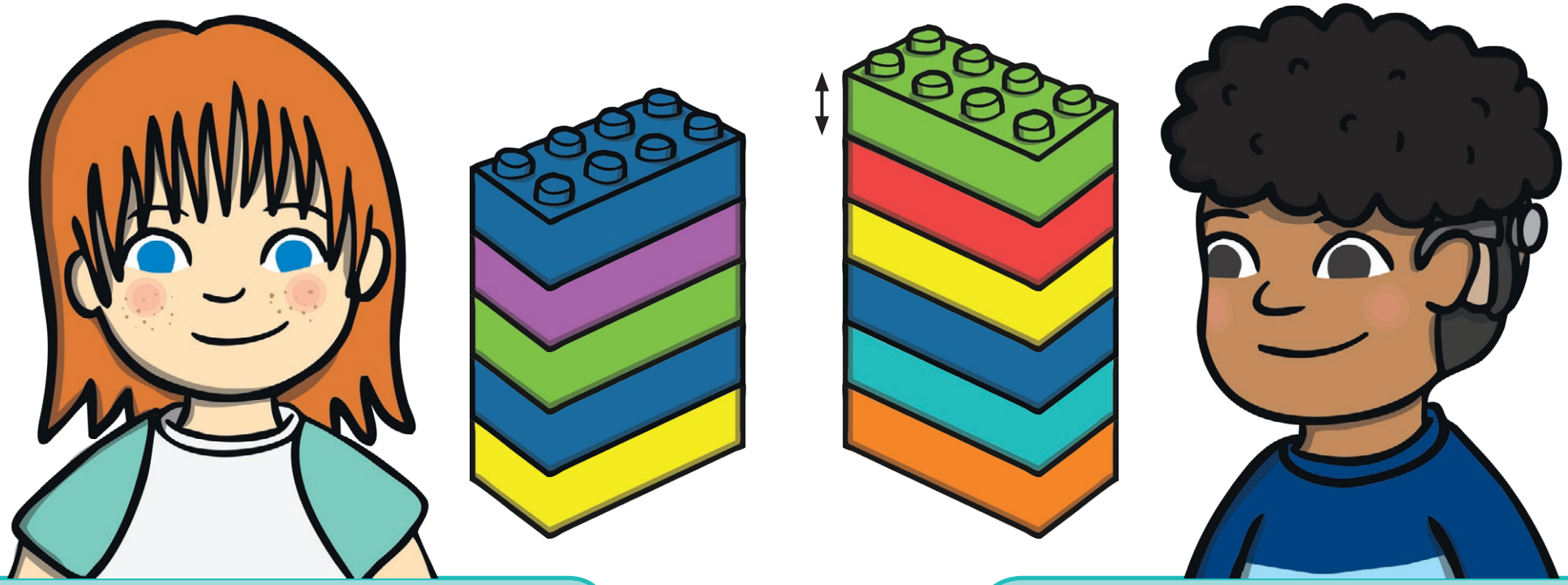

Anna and Ruben have used building bricks to build two towers.

Which tower is taller?

What is the difference between the number of bricks in each tower?

twinkl visit twinkl.com

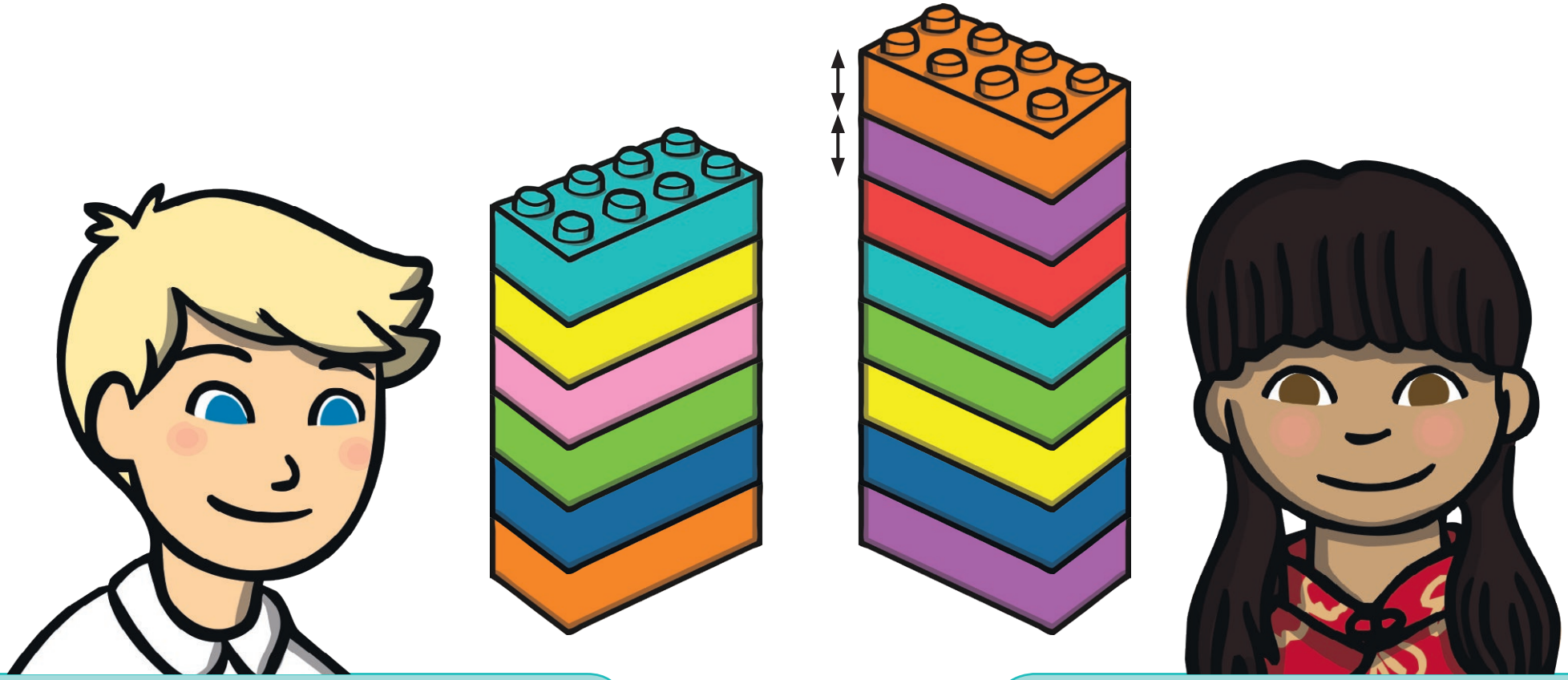

Leo and Yan have used building bricks to build two towers.

Which tower is taller?

What is the difference between the number of bricks in each tower?

twinkl visit twinkl.com