Name: _____ Date: _____

Build the shape

Build 3-D shapes from 2-D drawings

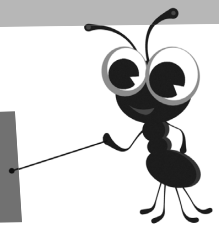

Challenges 1, 2, 3

Work out the least number of cubes you would need to make each shape into a cuboid.

Shape	Number of cubes needed
A	
B	
C	
D	

A

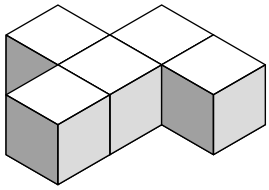

B

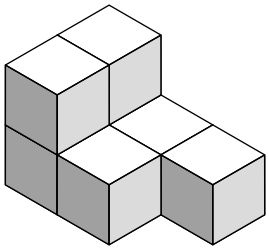

C

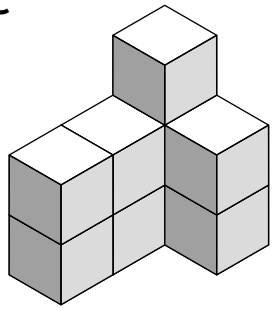

D

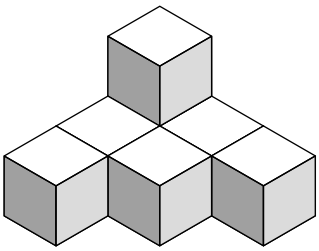

Challenges 2, 3

Work out the least number of cubes you would need to make each of the above shapes into a cube.

Shape	A	B	C	D
Number of cubes needed				

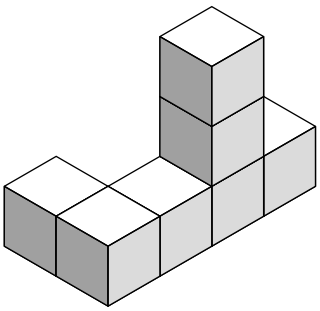

Challenge 3

Work out the least number of cubes you would need to make this shape into a cube.

Number of cubes needed: _____

Discuss the least number of cubes you would need to make the shape in Challenge 3 into a cuboid and then into a cube. Record your answers on the back of this sheet.

© HarperCollins*Publishers* Ltd. 2014