Please make sure that you print this resource at 100% so that all measurements are correct.
To do this, follow the relevant steps below.

Adobe Reader or Adobe Acrobat

- Adobe Reader is a free PDF viewer, from Adobe. To install a copy of Adobe Reader, go to https://get.adobe.com/uk/reader/.
- Once Adobe Reader is installed, open your PDF.
- Go to File>Print.
- Under 'Page Sizing & Handling', select 'Size'.
- From here, make sure that 'Actual Size' is selected.
- Print this page as a test, making sure that the shape below is the correct size once printed.
- If the test print is correct, print your PDF.

Foxit Reader

- Go to File>Print.
- Set the 'Scaling' to 'None'.
- Print this page as a test, making sure that the shape below is the correct size once printed.
- If the test print is correct, print your PDF.

Web Browser

- If printing from a web browser, such as Chrome, Firefox or Microsoft Edge make sure that your printer is set to print at 100%, either by unticking 'Fit to Page' or selecting 'Actual Size'.

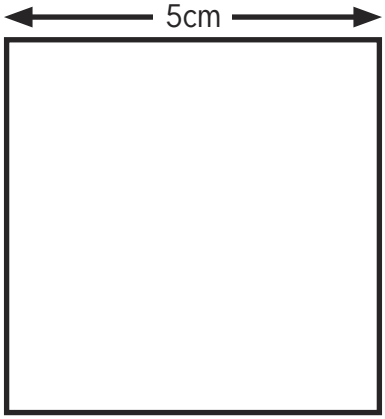

- Print this page as a test, making sure that the shape below is the correct size once printed.
- If the test print is correct, print your PDF.

Maths Revision

Number and Place Value

Counting

Count forwards and backwards in 4, 6, 7, 8, 9, 25, 50, steps of powers of 10 (10, 100, 1000, ...)

1. Continue the sequences:

   7, 14, 21, 28, 35, 42, _____, _____, _____, _____, _____,

   625, 600, 575, 550, 525, _____, _____, _____, _____, _____,

   57 382, 67 382, 77 382, 87 382, _____, _____, _____, _____, _____,

2. Find 10, 100 or 1000 more or less than a given number

   What is 100 less than 1902? What is 1000 more than 3249?

   _____ _____

3. Count forwards and backwards through zero

   Continue the sequence:

   6, 5, 4, 3, 2, 1, 0, -1, -2, -3 _____, _____, _____, _____, _____.

Place Value

Recognise the place value of each digit in up to four-digit numbers

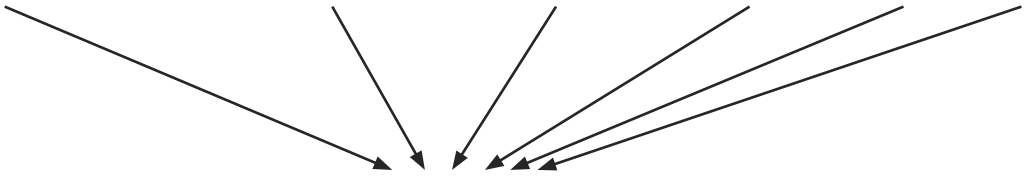

hundred thousands ten thousands thousands hundreds tens ones

245 392

4. Underline the thousands digit in 2769.

   Underline the hundred thousands digit in 347 053.

   Underline the tens digit in 209 740.

visit twinkl.com

Compare and Order Numbers

Compare using <, > or =

5. Write a number so that each sentence makes sense:

141 141 > _____

144 114 = _____

501 243 < _____

6. Order the following numbers from largest to smallest:

Smallest 121 211 11 112 122 211 11 211 122 121 Greatest

Identify, Represent and Estimate

Use models and representations of numbers

7.

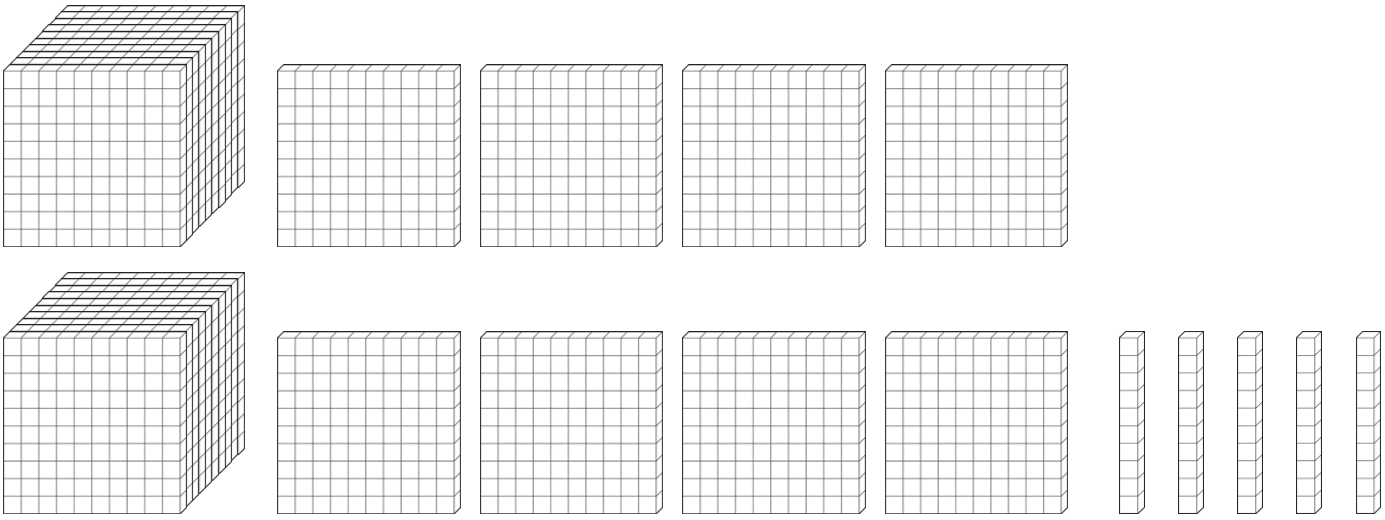

What number is shown? _____

Rounding

Round numbers to the nearest 10, 100, 1000, 10 000 or 100 000

8. 4500 rounded to the nearest 1000 is _____

253 450 to the nearest 10 000 is _____

visit twinkl.com

Read and Write Numbers in Numerals and Words

9. Complete the table:

Numerals	Words
	Three hundred and forty-four thousand, two hundred and eighty-five
855 102	
	Six hundred and twenty-two thousand, nine hundred and sixteen
120 563	

Roman Numerals

10. Use the following Roman numerals to represent numbers to 100:

Roman	Numeral
I	1
V	5
X	10
L	50
C	100
D	500
M	1000

CCXIX = _____

DCXXVI = _____

CMXLVIII = _____

MDCCCLXXI = _____

Solve Problems

11. Here are 3 years written in Roman Numerals. Order the years from earliest to latest:

MMIX MCMXCIX MMXV

visit twinkl.com

Addition and Subtraction

Add and Subtract Mentally

12. Add and subtract three-digit numbers and ones, tens and hundreds

376 + 3 = _____ 376 + 40 = _____ 376 + 200 = _____

Mental Methods

13. Add and subtract numbers mentally with larger numbers

15 672 – 3200 = _____

Formal Methods

14. Use a formal written method to calculate:

	7	2	6	9	8
+	6	1	5	6	2

	8	4	9	3	5
-	1	2	4	2	3

	6	4	8	1	2
-	2	9	3	6	4

visit twinkl.com

Estimate and Inverse

15. Estimate by rounding to check accuracy.
    Use the inverse to check the following calculations. Circle 'correct' or 'incorrect.'

    6470 + 1248 = 7718 correct/incorrect

    5905 - 2674 = 2231 correct/incorrect

Solve Problems

Multi-step problems

16. 8451 people visit a cinema on one day. There are two films showing. 3549 adults and 946 children see an adventure film, 1263 adults and a number of children see an animation.

    How many adults are there? _____

    How many children are there? _____

    How many children see the animation? _____

    How many more children see the animation than the adventure film? _____

visit twinkl.com

Multiplication and Division

Multiplication Tables

17. Fill in the missing numbers:

×	1	2	3	4	5	6	7	8	9	10	11	12
1	1		3		5	6		8		10	11	
2		4		8	10		14		18			24
3	3		9							30		36
4					20						44	
5						30					55	
6	6					36		48		60		72
7	7		21		35		49		63		77	
8				32			56		72		88	96
9	9	18			45			72		90		108
10	10		30			60						120
11			33		55						121	
12	12		36			72						144

Multiplying and Dividing

18. Use knowledge of place value and related facts to solve these calculations:

400 × 5 = _____ 630 ÷ 7 = _____

Multiply by 0 and 1 and divide by 1:

285 × 1 = _____ 285 × 0 = _____ 285 ÷ 1 = _____

Multiplying and dividing whole numbers and decimals by 10, 100 and 1000:

45 × 10 = _____ 6.7 × 100 = _____ 902 × 1000 = _____

59 ÷ 10 = _____ 4506 ÷ 100 = _____ 382 ÷ 1000 = _____

visit twinkl.com

Factor Pairs and Commutativity

19. What are all the factor pairs of 56? _____

    Use your factor pairs to solve:
    56 pencils are shared between 4 tables. How many pencils does each table receive?

    _____

20. Change the order of the numbers in these calculation without changing the answer:

    5 × 9 × 2 = 90 _____

    6 × 3 ×10 = 180 _____

Prime Numbers

21. List all the prime numbers up to 20. _____

    List all prime numbers between 20 and 30. _____

    What would be the first prime number after 100? _____

Square and Cube Numbers

22. Write these numbers into the correct place in the table:
    9, 144, 27, 4, 1, 8, 100, 81, 125, 16, 25, 64, 121

Square Numbers	Cube Numbers

visit twinkl.com

Formal Methods

23. Use formal written methods to multiply:

			2	7
		x		4
		3	8	2
	x			7
	2	4	7	1
x				6

24. a) Use the formal long multiplication method to calculate:

			2	7
		x	1	4

visit twinkl.com

b) Use a short division method to solve these problems:

	4	7	6			5	4	8	7		

25. Fill in the missing numbers to complete the calculations.

☐ × 3 = 45 or 56 ÷ ☐ = 14

Word Problems:

26. A teacher has four new boxes of pencils, each with 12 pencils, and a tray with 37 pencils. The teacher shares equally all the pencils between 5 tables. How many pencils does each table receive? Show your working out below.

Scaling Problems with Simple Fractions

27. 12 pizzas are cut into quarters. Into how many pieces of pizza will the pizzas be cut?

_____

Correspondence problems

28. Jenna has 2 t-shirts and 4 pairs of shorts. How many different combinations of the t-shirts and shorts does Jenna have? _____

29. 120 pencils are shared equally between 3 classes. How many pencils will they each receive?

_____

visit twinkl.com

Fractions

30.

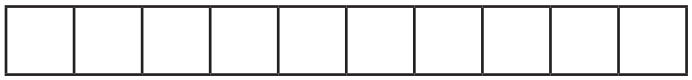

Shade to show 7/10:

Shade to show 46/100:

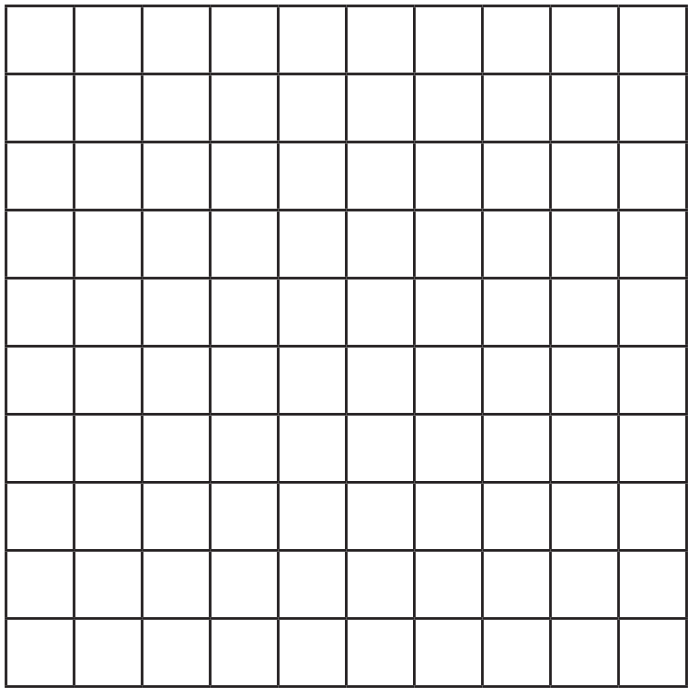

Fraction of a Set of Marbles

31.

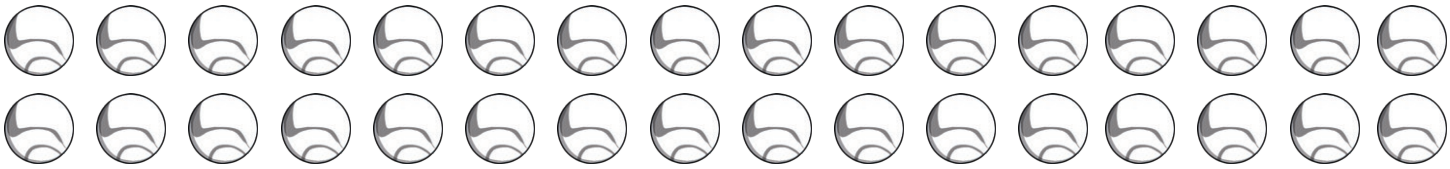

Find $\frac{5}{8}$ of these marbles by circling:

Equivalent Fractions

32.

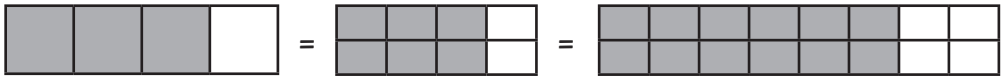

Write in the missing fractions

____ ____ ____

visit twinkl.com

1															
$\frac{1}{2}$								$\frac{1}{2}$							
$\frac{1}{4}$				$\frac{1}{4}$				$\frac{1}{4}$				$\frac{1}{4}$			
$\frac{1}{16}$	$\frac{1}{16}$	$\frac{1}{16}$	$\frac{1}{16}$	$\frac{1}{16}$	$\frac{1}{16}$	$\frac{1}{16}$	$\frac{1}{16}$	$\frac{1}{16}$	$\frac{1}{16}$	$\frac{1}{16}$	$\frac{1}{16}$	$\frac{1}{16}$	$\frac{1}{16}$	$\frac{1}{16}$	$\frac{1}{16}$

1																							
$\frac{1}{3}$								$\frac{1}{3}$								$\frac{1}{3}$							
$\frac{1}{6}$				$\frac{1}{6}$				$\frac{1}{6}$				$\frac{1}{6}$				$\frac{1}{6}$			
$\frac{1}{12}$				$\frac{1}{12}$				$\frac{1}{12}$				$\frac{1}{12}$				$\frac{1}{12}$			
$\frac{1}{24}$	$\frac{1}{24}$	$\frac{1}{24}$	$\frac{1}{24}$	$\frac{1}{24}$	$\frac{1}{24}$	$\frac{1}{24}$	$\frac{1}{24}$	$\frac{1}{24}$	$\frac{1}{24}$	$\frac{1}{24}$	$\frac{1}{24}$	$\frac{1}{24}$	$\frac{1}{24}$	$\frac{1}{24}$	$\frac{1}{24}$	$\frac{1}{24}$	$\frac{1}{24}$	$\frac{1}{24}$	$\frac{1}{24}$	$\frac{1}{24}$	$\frac{1}{24}$	$\frac{1}{24}$	$\frac{1}{24}$

1																							
$\frac{1}{5}$				$\frac{1}{5}$				$\frac{1}{5}$				$\frac{1}{5}$				$\frac{1}{5}$			
$\frac{1}{10}$				$\frac{1}{10}$				$\frac{1}{10}$				$\frac{1}{10}$				$\frac{1}{10}$			
$\frac{1}{20}$	$\frac{1}{20}$	$\frac{1}{20}$	$\frac{1}{20}$	$\frac{1}{20}$	$\frac{1}{20}$	$\frac{1}{20}$	$\frac{1}{20}$	$\frac{1}{20}$	$\frac{1}{20}$	$\frac{1}{20}$	$\frac{1}{20}$	$\frac{1}{20}$	$\frac{1}{20}$	$\frac{1}{20}$	$\frac{1}{20}$	$\frac{1}{20}$	$\frac{1}{20}$	$\frac{1}{20}$	$\frac{1}{20}$

33. Write 3 fractions that are equivalent to $\frac{1}{3}$ _____,_____,_____

Add and Subtract Fractions with the Same Denominator and with Denominators that are Multiples

34. Find the missing equivalent fractions.

$\frac{1}{8} + \frac{3}{8} = \frac{4}{8} =$

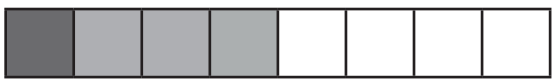

$\frac{5}{8} - \frac{3}{8} = \frac{2}{8} =$

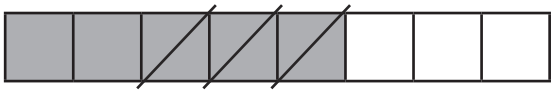

visit twinkl.com

Compare and Order

Unit fractions

35. a) Order these fractions from smallest to greatest:

smallest $\frac{1}{6}$ $\frac{1}{3}$ $\frac{1}{8}$ $\frac{1}{4}$ greatest

b) Use <. > or = to compare these fractions:

$\frac{1}{5}$ ☐ $\frac{3}{5}$

$\frac{5}{8}$ ☐ $\frac{1}{4}$

Mixed Numbers and Improper Fractions

36. Write the improper fraction:

Mixed fraction $1\frac{1}{5}$ = - Improper fraction

Multiply Fractions

37. Complete the missing fractions:

$\frac{2}{3} \times 5 = \frac{\square}{3} = 3\frac{\square}{3}$

Decimal Equivalents

38. Complete the missing tenths, hundredths and decimals:

$\frac{\quad}{10}$ = 0.7 $\frac{\quad}{100}$ = 0.43

$\frac{1}{4}$ = 0.2_ $\frac{1}{2}$ = 0.__ $\frac{3}{4}$ = 0.7_

Write decimals as a fraction:

0._____ = $\frac{67}{100}$

visit twinkl.com

Division by 10 and 100

39.

2 ÷ 10 = _____ 2 ÷ 100 =_____ 25 ÷ 10 = _____ 25 ÷ 100 = _____

Rounding Decimals

40. Round these decimals to the nearest whole number:

0.5 rounds to _____

2.35 rounds to _____

Round this decimal to one decimal place:

0.05 rounds to _____

Read, Write, Order and Compare Decimals

41. Write the decimal in digits:

zero ones, four tenths and five hundredths. _____

two ones, three tenths and four hundredths. _____

Percentages

42. Complete the missing percentages:

_____% = $\frac{50}{100}$ = $\frac{1}{2}$ 41% = $\frac{\quad}{100}$

Solve Problems

Fractions

43. Adil divides his marbles into tenths. He wants to give two friends an equal number of marbles but still have 3 times more than their individual amounts. What fractions could he split his marbles into?

visit twinkl.com

Measure and Money Problems

44. a) Ellie buys a new shirt for £4.75 and a pair of trousers for £3.50 in a sale. She pays with a £10 note. What change will she receive?

b) A bag of potatoes weigh 2.45kg. How much will 4 bags weigh?

Decimal Problems to 3 Decimal Places

45. A packet of sugar weighs 1.348kg. $\frac{3}{4}$ kg is used to bake some cakes.

How much will the packet weigh now?

Knowing Percentage and Decimal Equivalents

46. Order the following from smallest to largest:

25%, 0.3, $\frac{2}{5}$

visit twinkl.com

Measurement

Estimate, Measure, Compare, Add and Subtract

47.

Lengths (mm/cm/m)

Measure and draw lines using a ruler in centimetres (cm) or millimetres (mm).

This line is _____cm or _____mm long.

Mass (g/kg)

Measure the mass of objects using different scales

48. 3 apples weigh 435g. One is eaten, and the 2 remaining apples weigh 285g. What is the mass of the eaten apple?

Capacity (ml/l)

49.

Circle the jug which has more water:

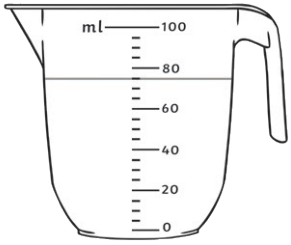

75ml

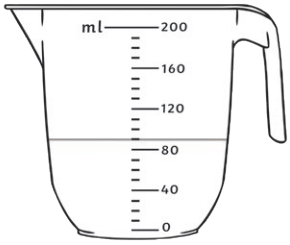

90ml

Convert between units

50.

Complete the missing conversions:

Length:

1 km = _____m

1m = _____cm or _____mm

1cm = _____mm

Mass:

1kg = _____g

Capacity/ Volume:

1l = _____ml

Time:

1 year = _____days

1 week = _____days

1 day = _____hours

1 hour = _____minutes

1 minute = _____seconds

visit twinkl.com

Perimeter

51.

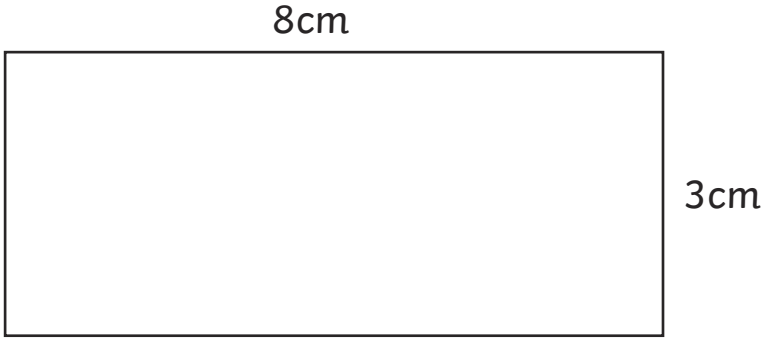

Calculate the perimeter:

Perimeter = _____cm.

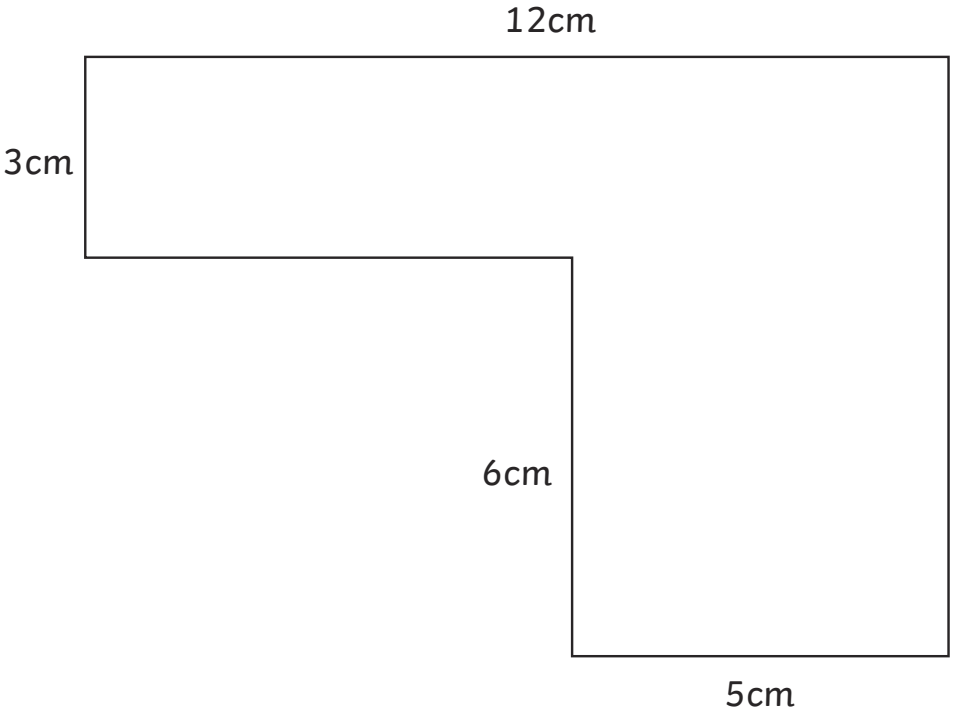

Measure and calculate the perimeter of rectilinear shapes (including squares)

Perimeter = _____cm.

visit twinkl.com

Area

52. a)

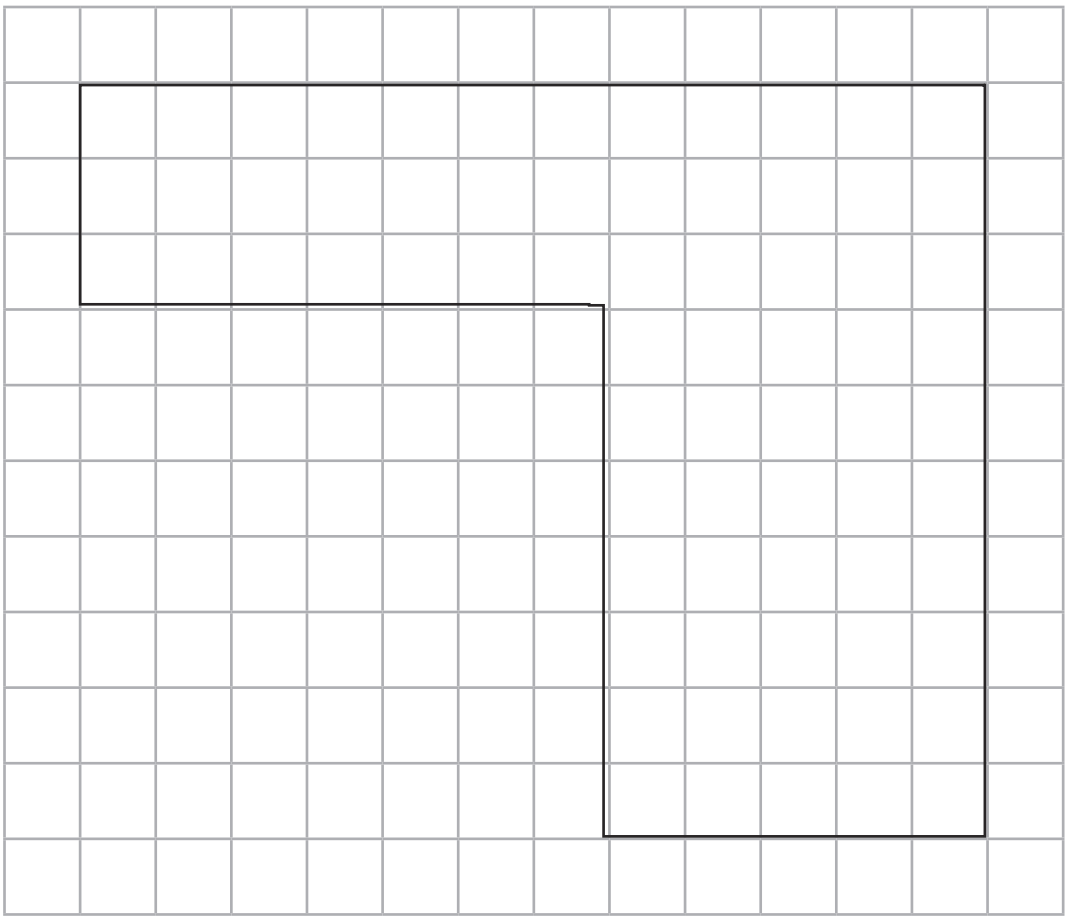

Calculate the area of this rectilinear shape by counting squares:

Area = _____cm²

b)

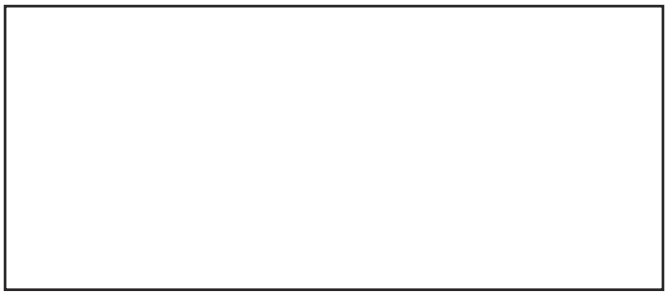

Measure the sides of the rectangle and calculate the area:

Area = _____cm × _____cm = _____cm²

c)

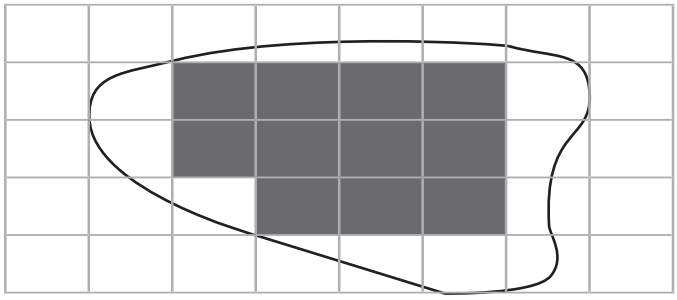

Estimate the area of this irregular shape:

_____

visit twinkl.com

Money

53. Add and subtract giving change

Jude buys a bag of apples for £2.25 and some avocados for £3.15.How much change will he get from £20?

Time

54. Analogue clocks and 12/24 hour time

a)

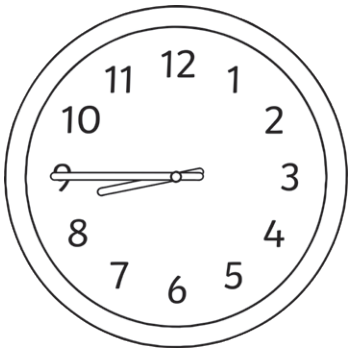

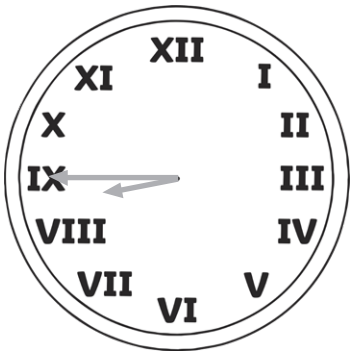

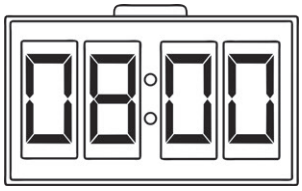

What time do these clocks show? _____

b) The maths lesson lasted 1 hour and 5 minutes. The art lesson was one hour and twenty minutes. Which lesson was longer and by how long? _____

c) A film lasts 136 minutes. How long is the film in hours and minutes?

_____ **hours and** _____ **minutes**

Solve Problems

55. a) 2 equal bottles of water contain 500ml of drink. How many litres will 7 bottles hold?

b) A 6.5kg bag of soil is divided into 20 pots equally. Each pot needs 0.5kg. How much more soil does each pot need after the bag is used up?

visit twinkl.com

2D Shapes

56.

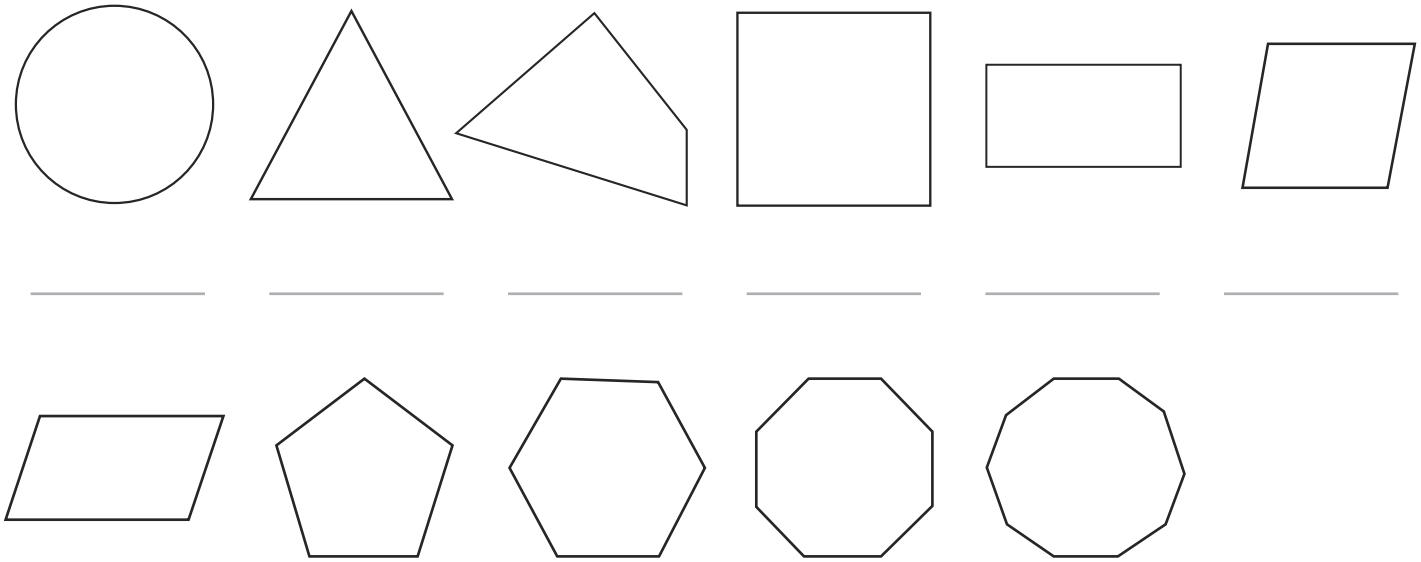

Label the shapes.

57. Draw a square on 1cm squared paper with sides of 4cm.

visit twinkl.com

58.

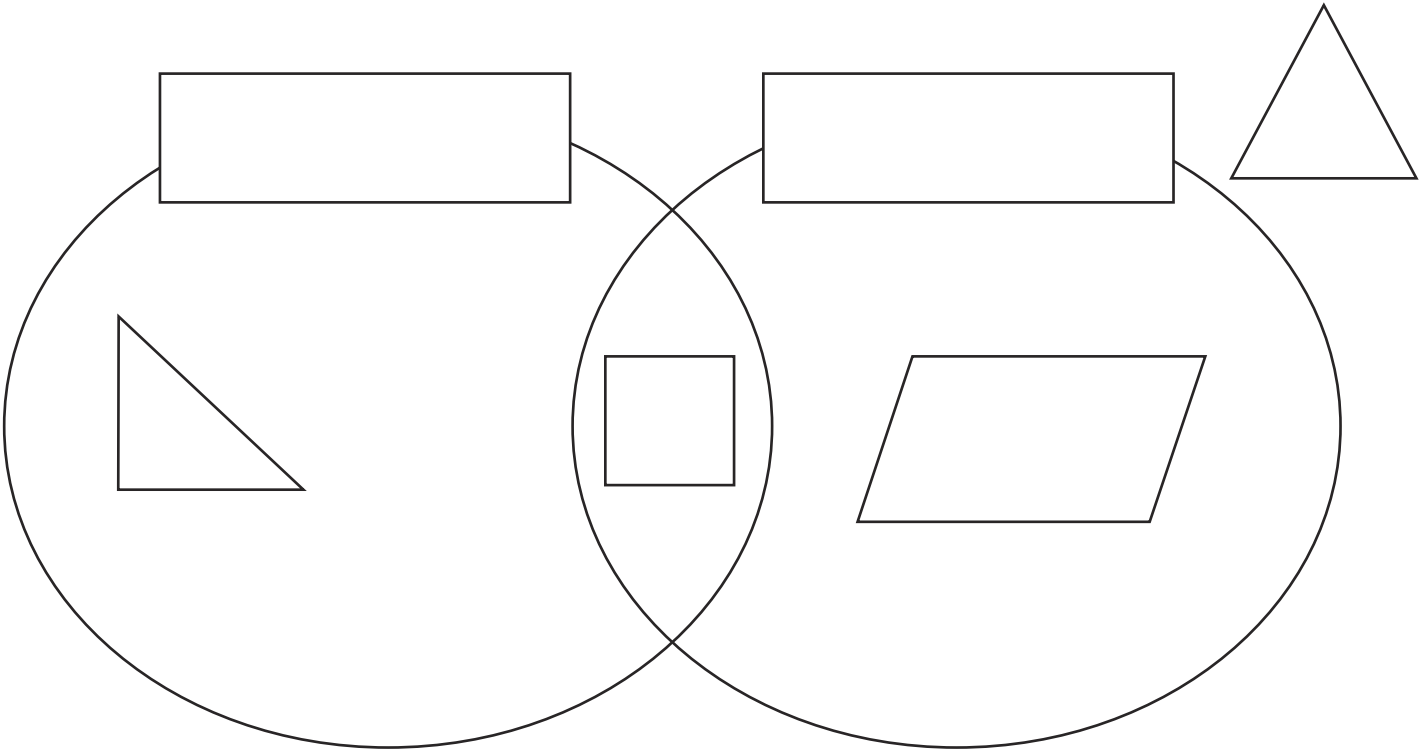

Write suitable titles for this Venn diagram:

Triangles

59. Label the triangles.

_____ (all sides and angles equal)

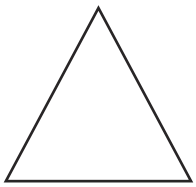

_____ (2 sides and angles equal)

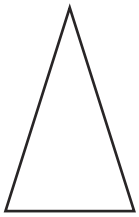

_____ (no sides and angles equal)

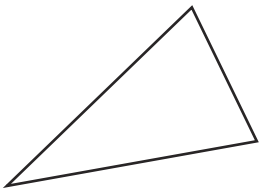

_____ (one angle a right angle)

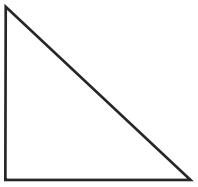

visit twinkl.com

3D Shapes

60. Label the shapes:

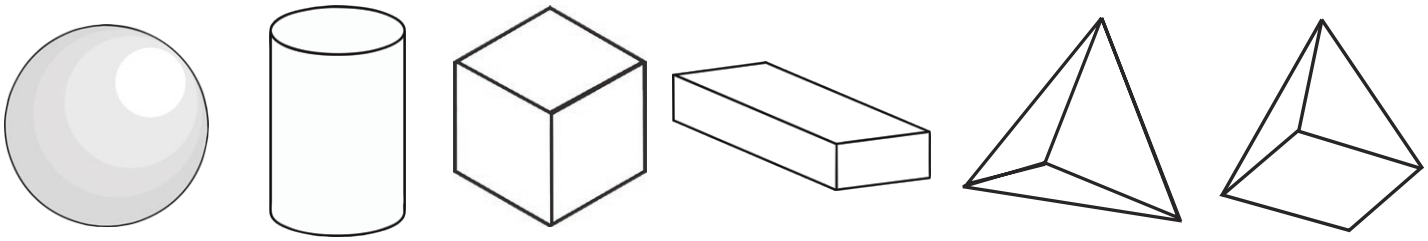

_____ _____ _____ _____ _____ _____

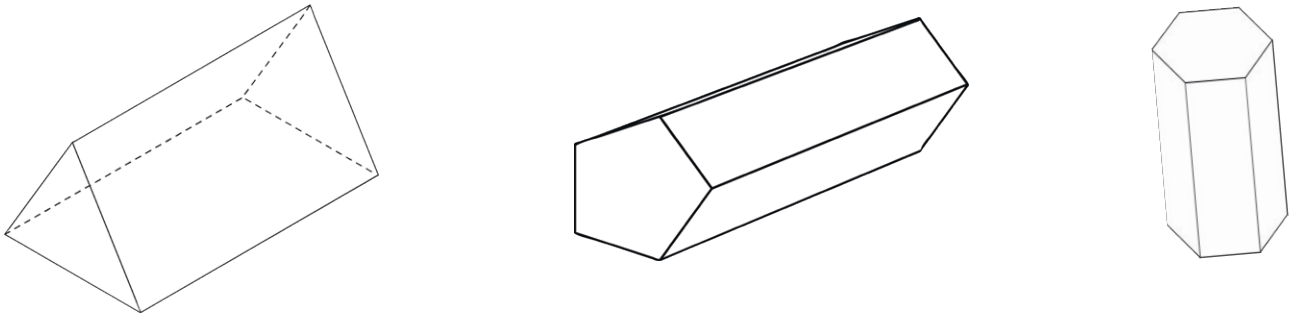

_____ _____ _____

Recognise 2D representations and make models from modelling materials

Angles

61. Complete the statements:

An _____ measures a turn.

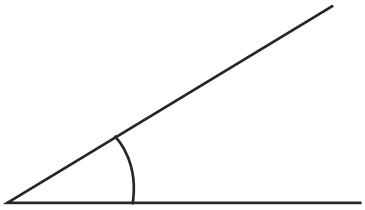

A _____ _____ is the corner of a square.

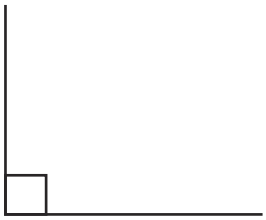

_____ right angles make a straight line.

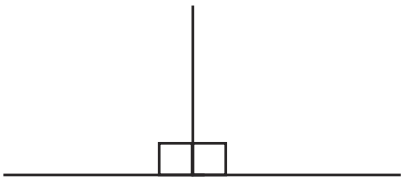

An _____ angle is less than a right angle (90°).

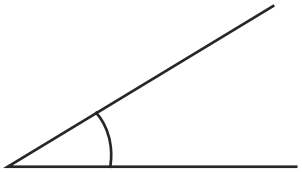

An _____ angle is between a right angle and a straight line.

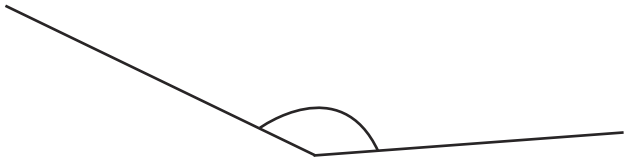

visit twinkl.com

Draw and Measure Angles

62. a)

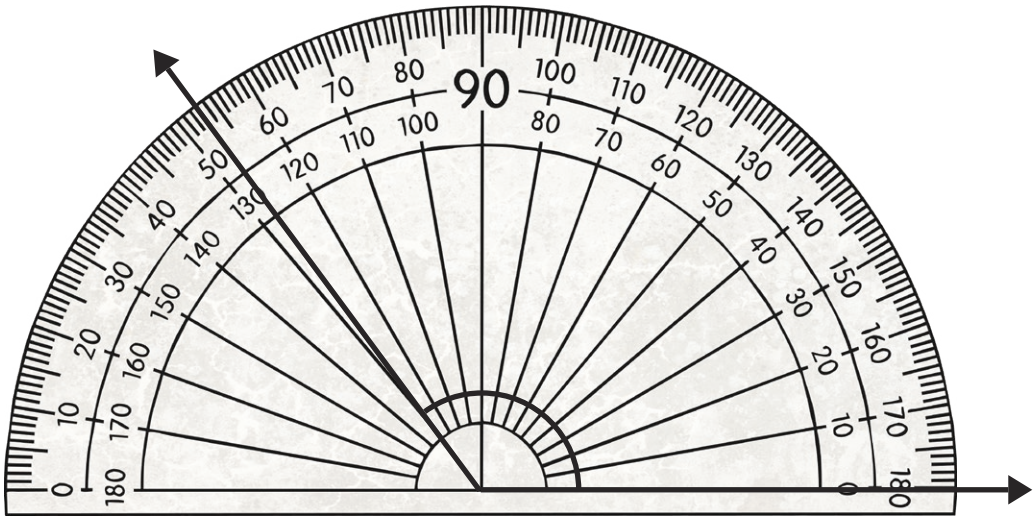

Measure the angle: _____

b) Calculate the missing angles:

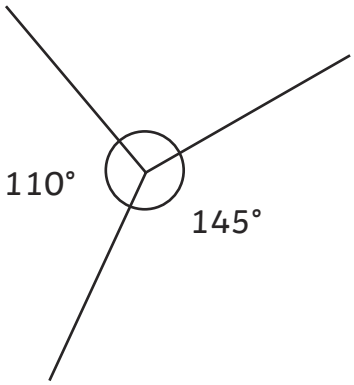

c)

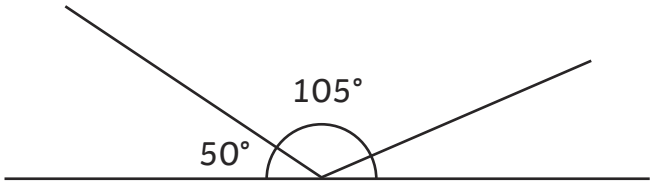

One right angle = _____° Two right angles = _____° Three right angles = _____°

visit twinkl.com

Lines

63.

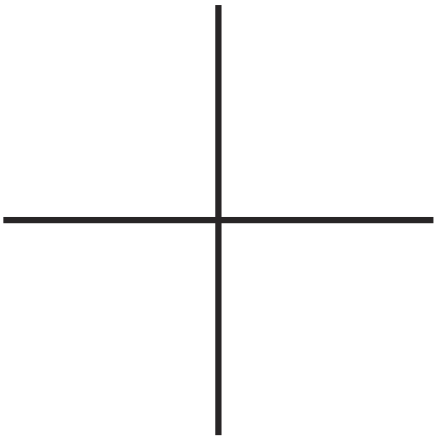

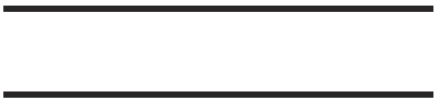

Label the lines using the word bank:

vertical
parallel
horizontal
perpendicular

visit twinkl.com

Symmetry

64.

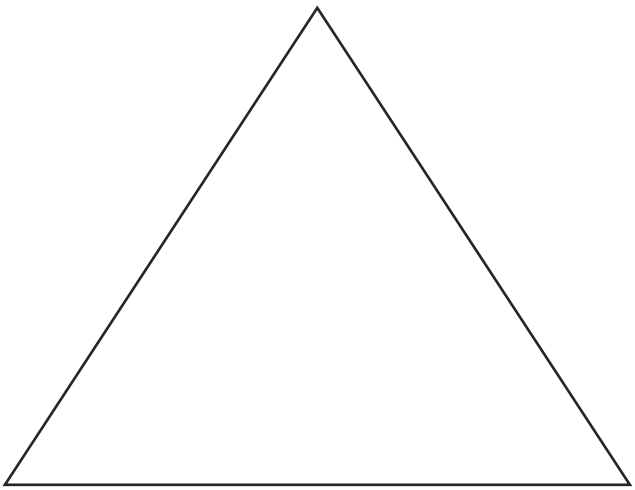

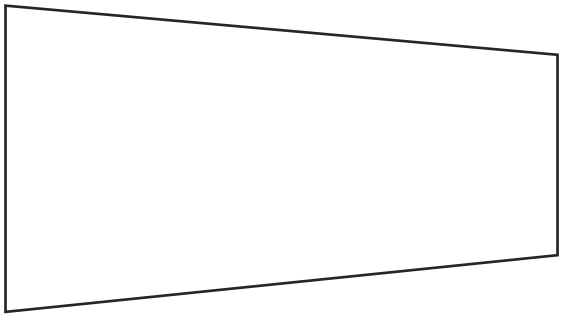

Mark the lines of symmetry in these shapes:

Complete the symmetrical figure:

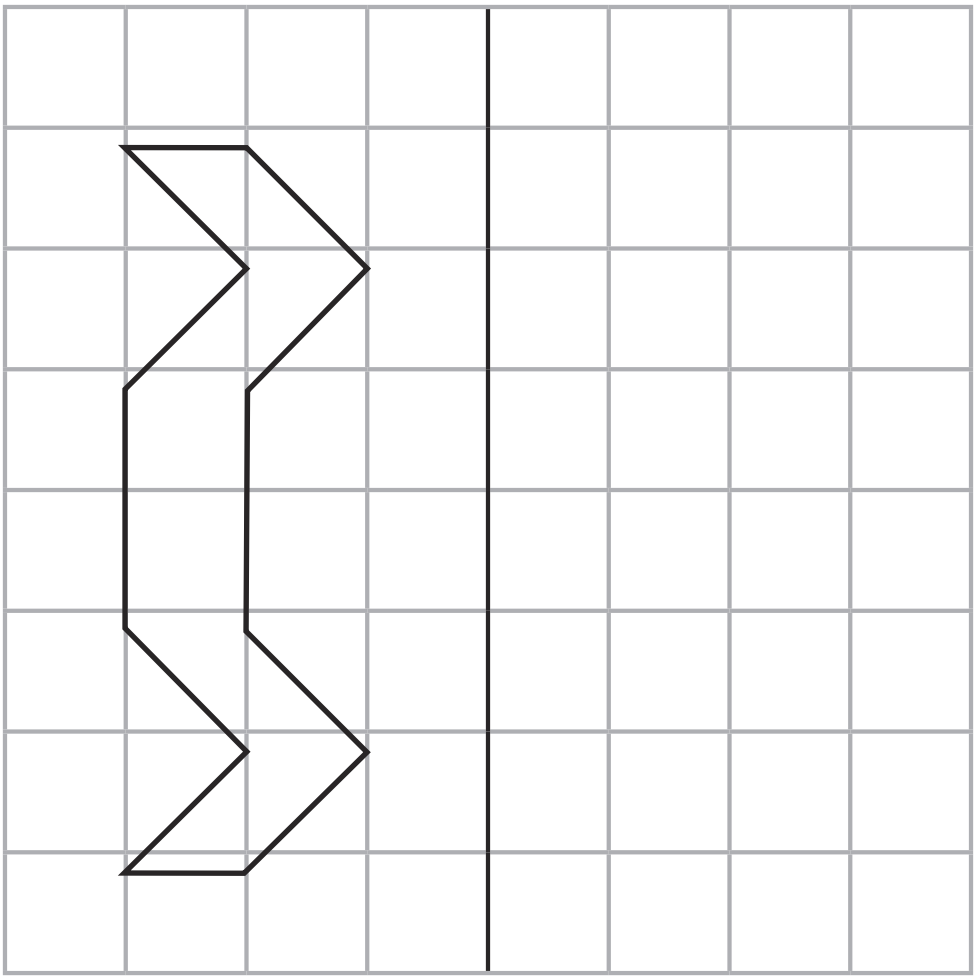

visit twinkl.com

Regular and Irregular Polygons

65.

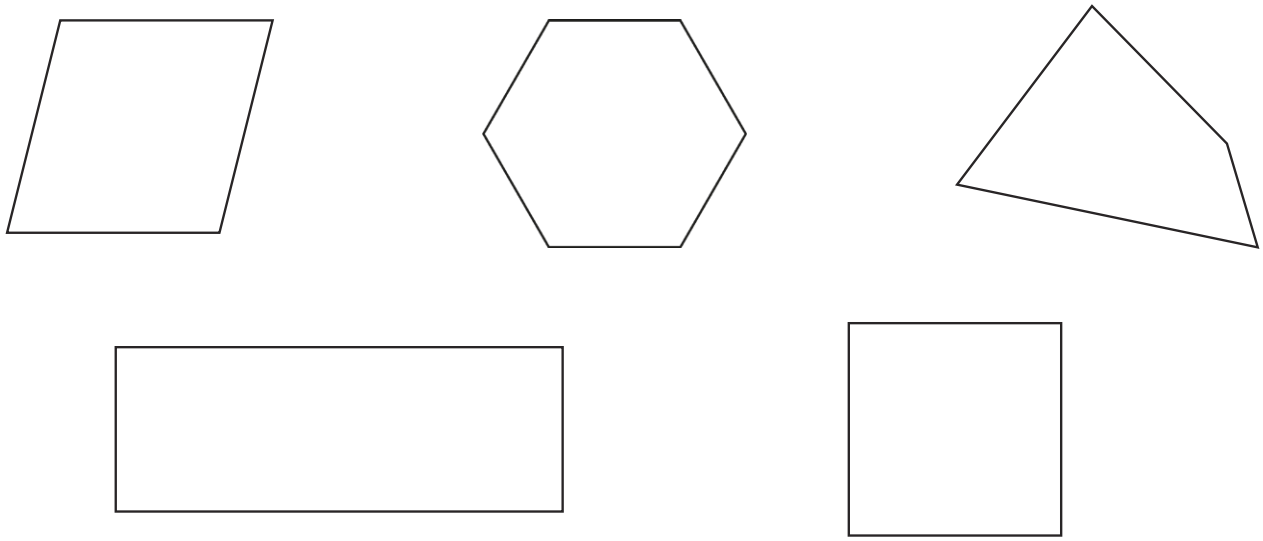

Circle the regular polygons:

Geometry – Position and Direction

Coordinates

66.

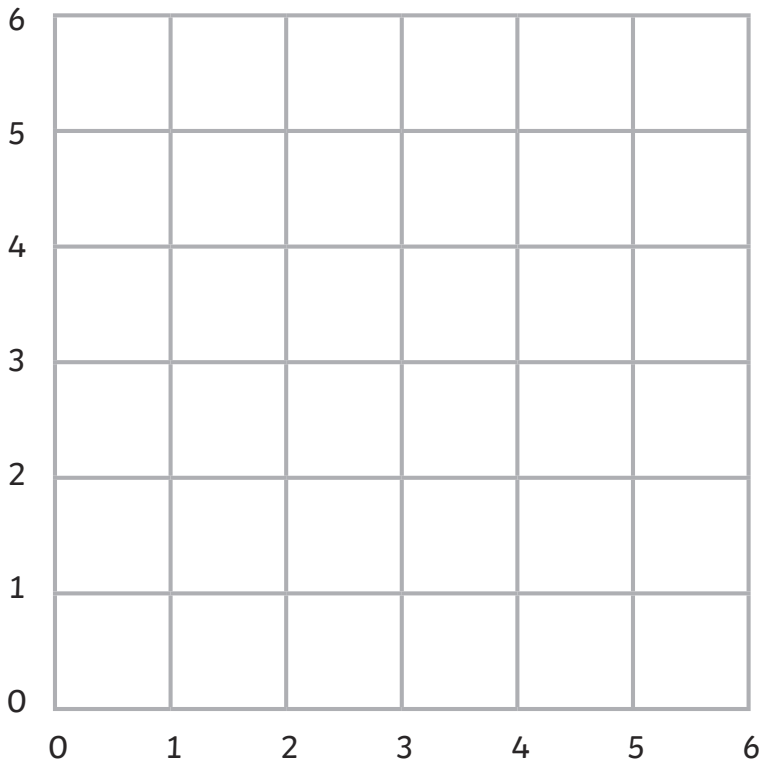

Label A, B and C The coordinates are

A (1,3)

B (2,4)

C (4,2)

What are the coordinates of the point that will complete a rectangle? _____

visit twinkl.com

Translation

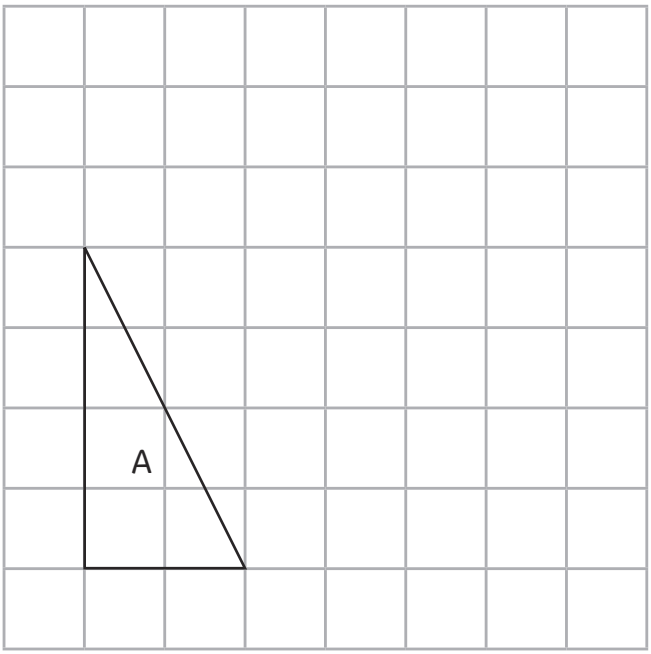

The triangle A is translated three squares to the right and two squares up to triangle B.

Mark triangle B

Reflection

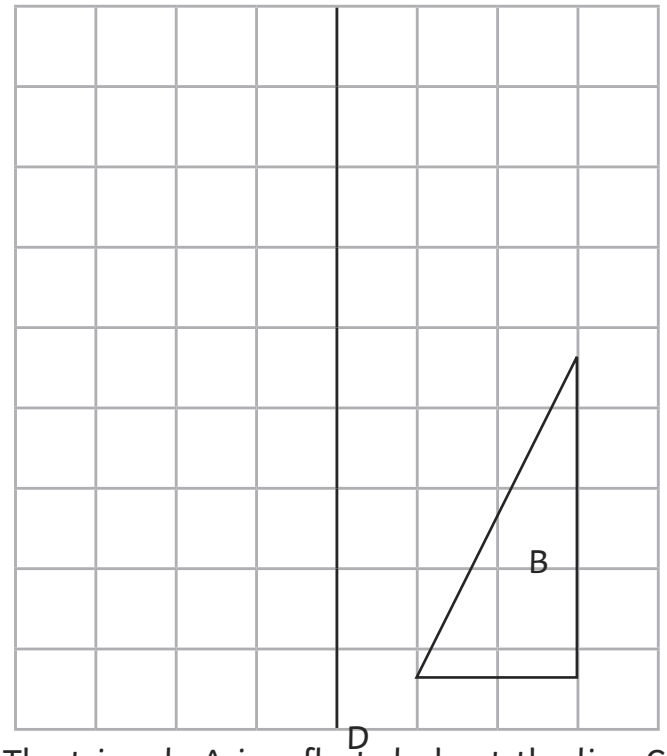

The triangle A is reflected about the line CD to triangle B.

Statistics

67. Present data in these graphs and tables and solve problems:

Pictograms

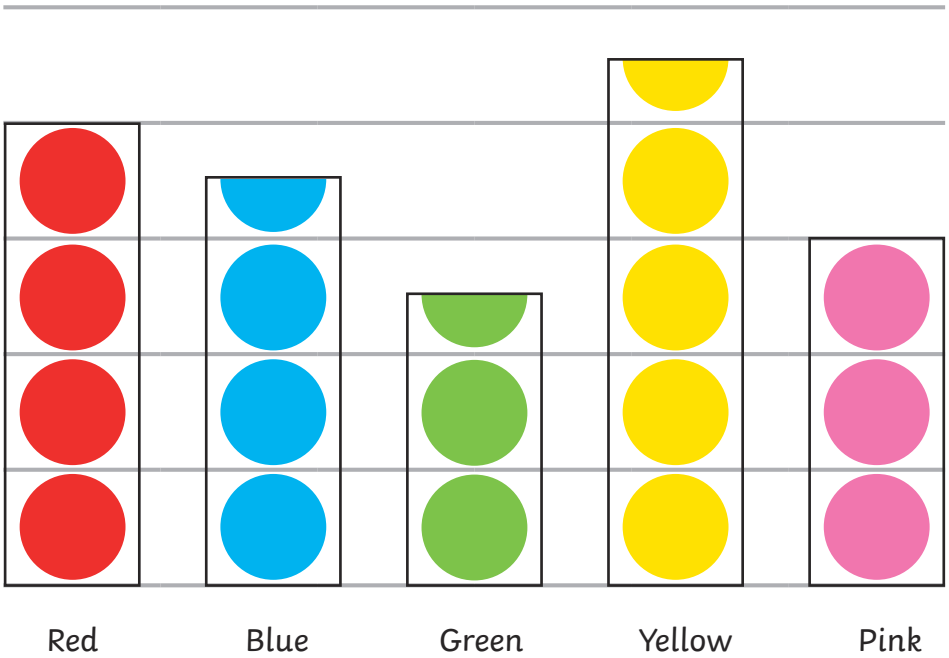

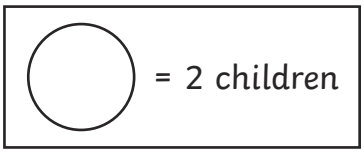

Favourite Colour

a) How many children chose their favourite colour? _____

visit twinkl.com

Bar Charts

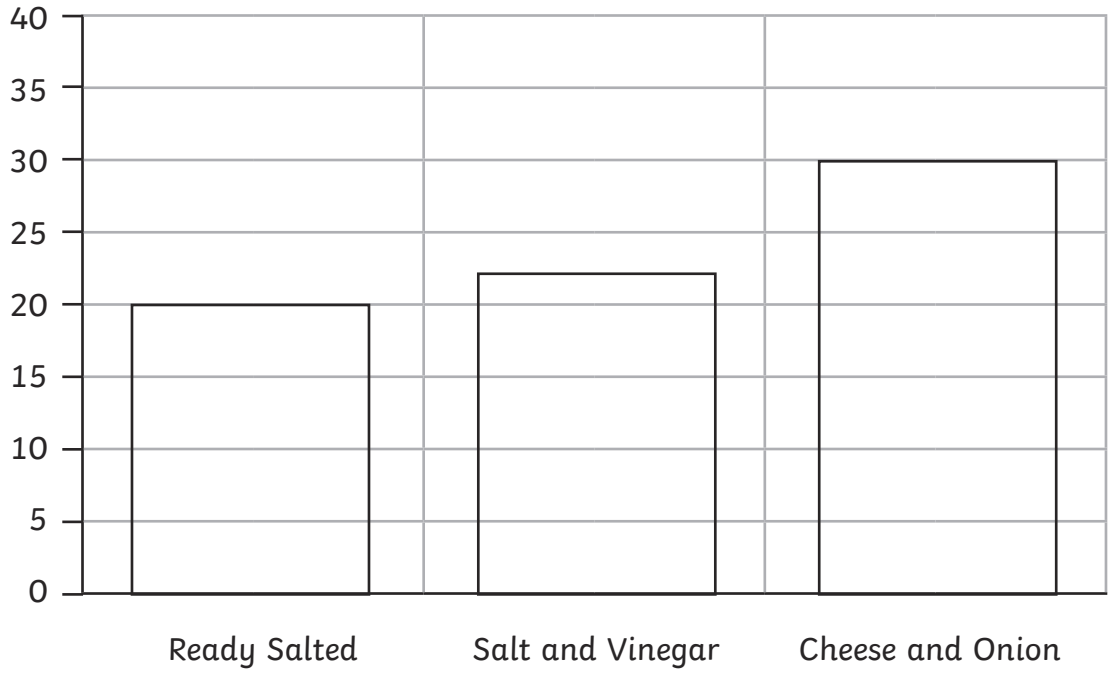

a)

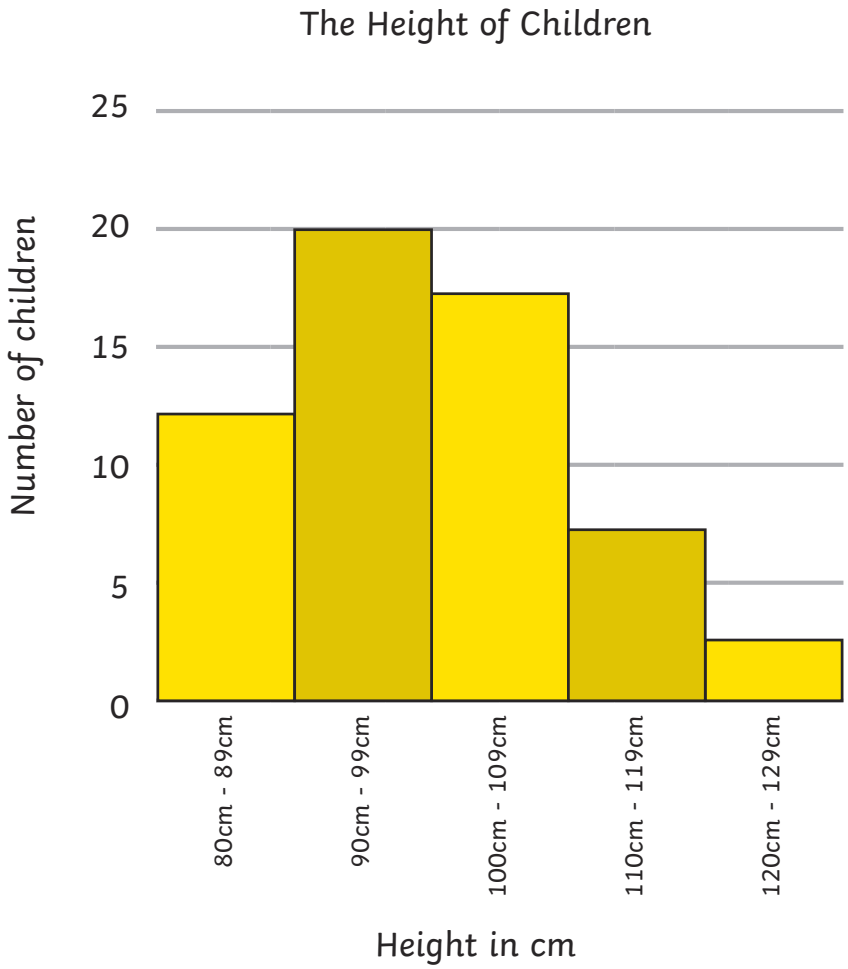

How many more children chose cheese and onion as their favourite crisps than ready salted?

c) How many children are shorter than 1m? _____

visit twinkl.com

Tables

	Monday	Tuesday	Wednesday	Thursday
Saturn	2	1	3	4
Twin	0	2	2	3
Stars	5	3	2	0
Cluster	2	2	2	2
Treasure	1	3	5	0
Tiger	6	3	4	1
Plimmy	1	3	2	2

d) Which chocolate bar is the most popular? _____

Time Graphs

Number of Children Who Have a School Meal

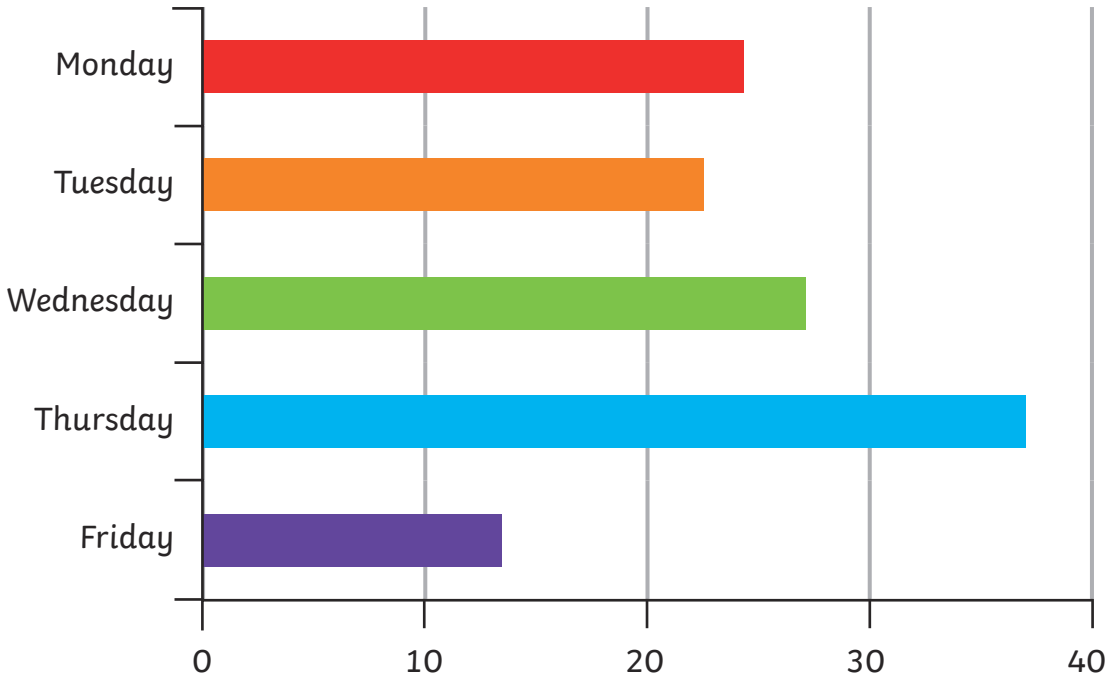

e) How many children had a school meal during the week? _____

visit twinkl.com

Line Graphs

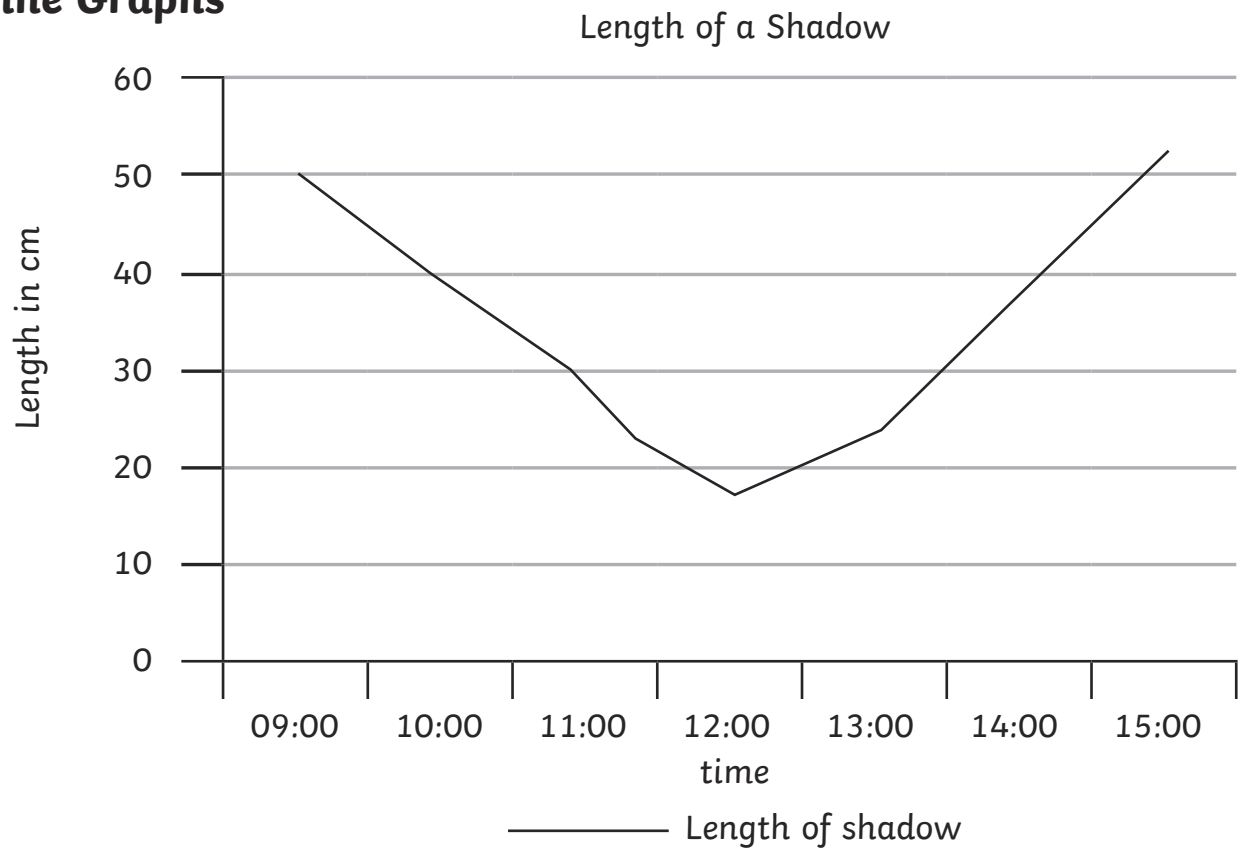

f) In which hour was the largest change in the length of the shadow? _____

Time Graphs

Train timetable from London to Newcastle

Destination	Journey A	Journey B	Journey C
London	10:20	11:30	16:40
Derby	12:20		18:00
Sheffield	12:40	13:10	18:30
Hull	13:20	13:55	19:15
Newcastle	14:25	14:40	

g) Which train takes the least time to get from London to Hull? _____

visit twinkl.com