Name: _____ Date: _____

# Pencil pot problems

## Use doubles to work out addition calculations

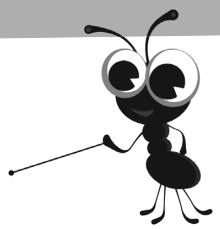

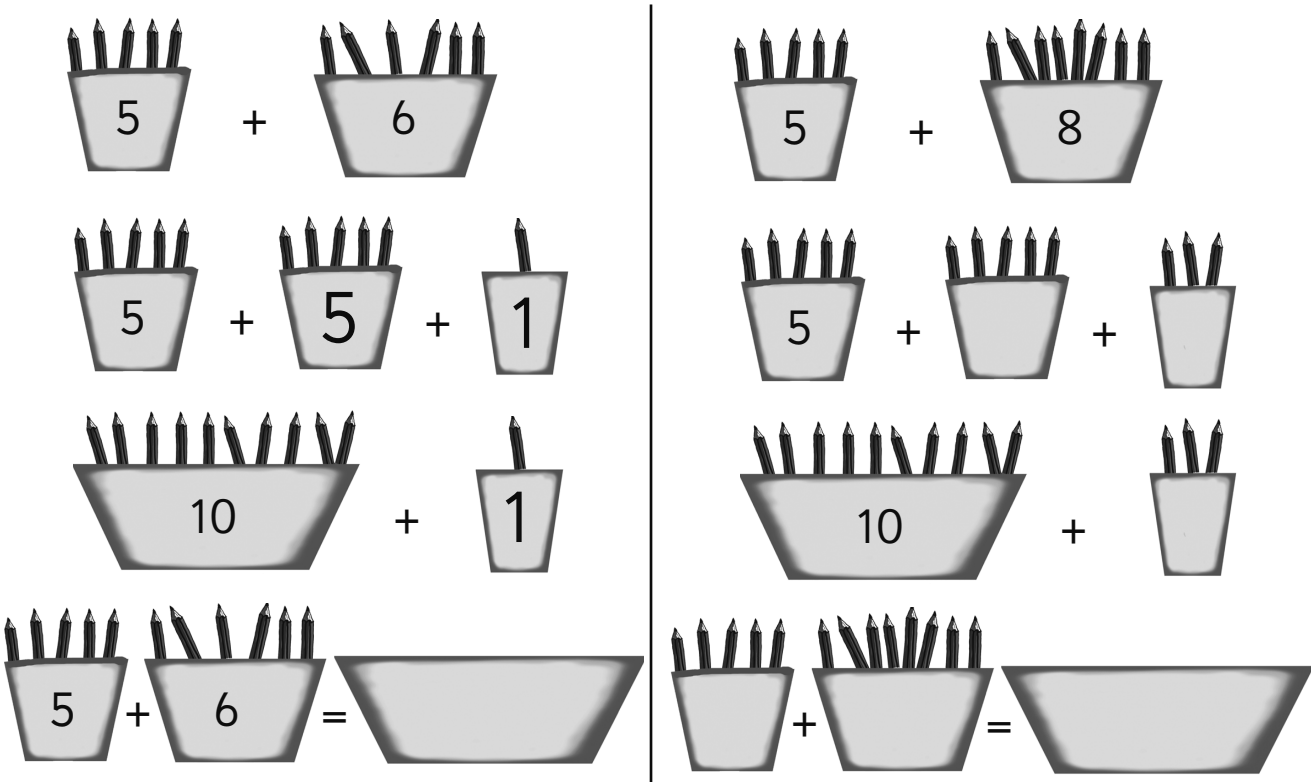


**Teacher's notes**

Using the pencils to help, children write the missing numbers on the pencil pots. They draw the total number of pencils in the last pot of each set.

© HarperCollins*Publishers* Ltd. 2014