Name : _____ Score : _____

Teacher : _____ Date : _____

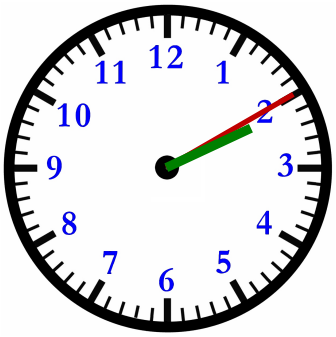

Clock A

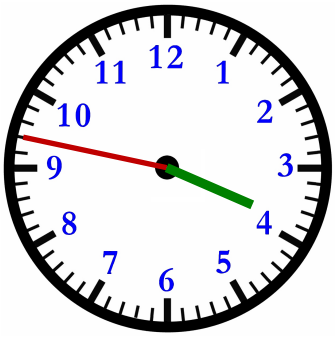

Clock B

What time is on Clock A ? _____

What time is on Clock B ? _____

How much time has elapsed between Clock A and B ? _____

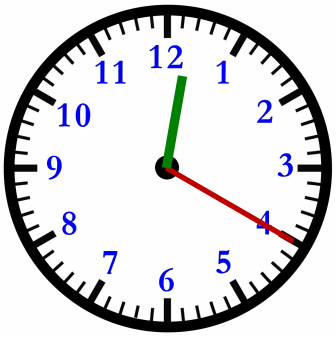

Clock A

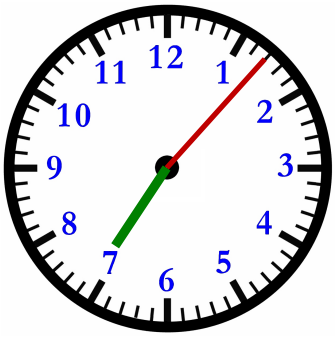

Clock B

What time is on Clock A ? _____

What time is on Clock B ? _____

How much time has elapsed between Clock A and B ? _____

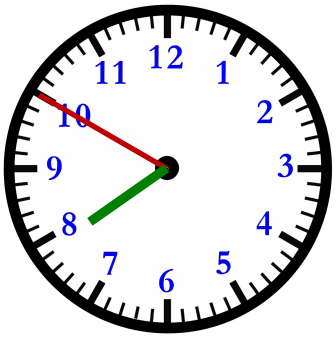

Clock A

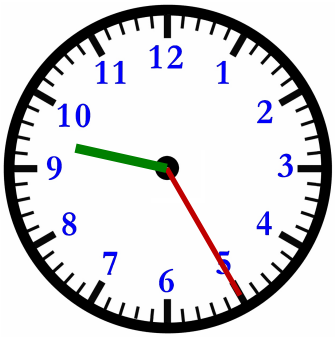

Clock B

What time is on Clock A ? _____

What time is on Clock B ? _____

How much time has elapsed between Clock A and B ? _____

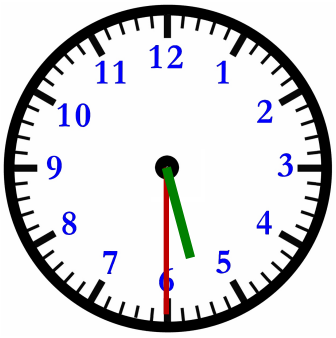

Clock A

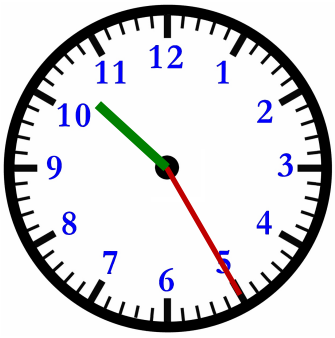

Clock B

What time is on Clock A ? _____

What time is on Clock B ? _____

How much time has elapsed between Clock A and B ? _____

Math-Aids.Com

Name : _____ Score : _____

Teacher : _____ Date : _____

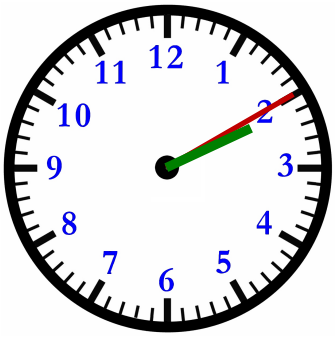

Clock A

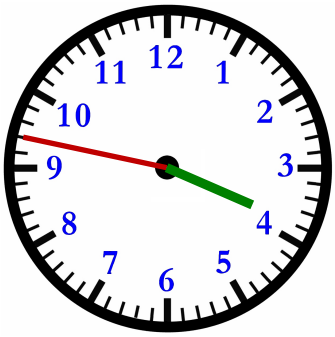

Clock B

What time is on Clock A ? 2:10

What time is on Clock B ? 3:47

How much time has elapsed between Clock A and B ? 1 hrs and 37 mins

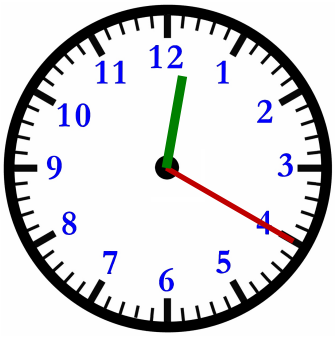

Clock A

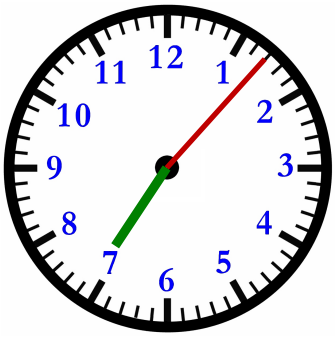

Clock B

What time is on Clock A ? 12:20

What time is on Clock B ? 7:07

How much time has elapsed between Clock A and B ? 6 hrs and 47 mins

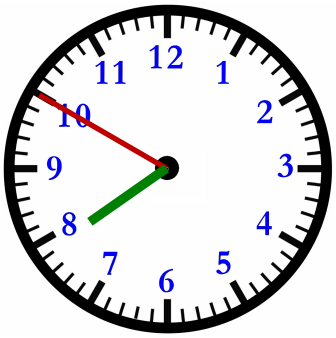

Clock A

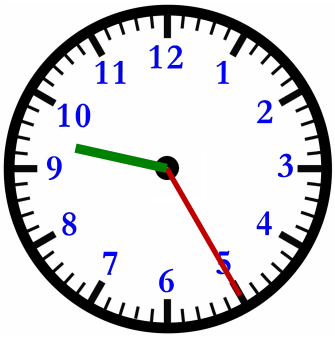

Clock B

What time is on Clock A ? 7:50

What time is on Clock B ? 9:25

How much time has elapsed between Clock A and B ? 1 hrs and 35 mins

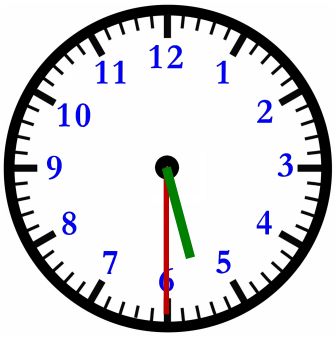

Clock A

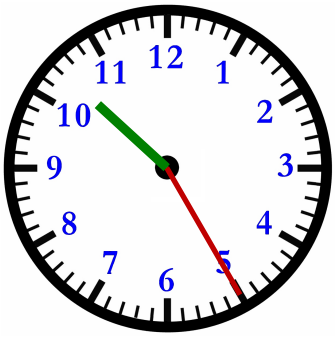

Clock B

What time is on Clock A ? 5:30

What time is on Clock B ? 10:25

How much time has elapsed between Clock A and B ? 4 hrs and 55 mins

Math-Aids.Com