Name: _____ Date: _____

How many are there?

Solve word problems

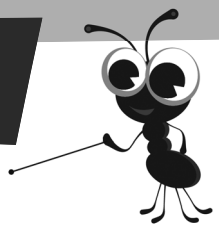

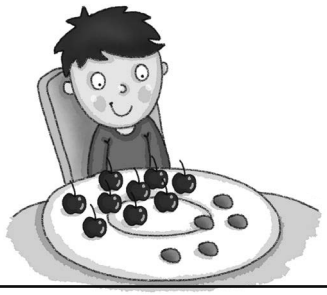

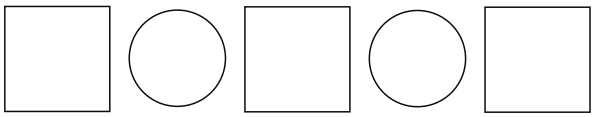

There were 14 cherries on the plate.

Samir ate 5.

How many were left?

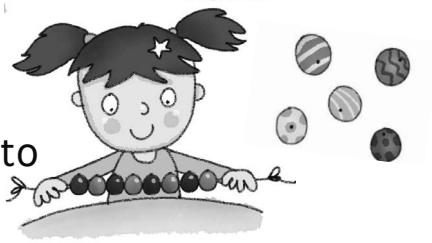

Hattie threaded 8 beads onto a lace.
Then she threaded 5 more.

How many beads altogether?

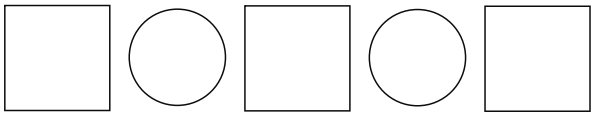

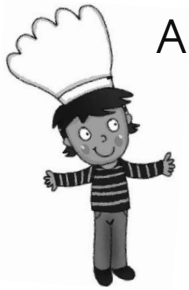

Amir baked 15 cakes.

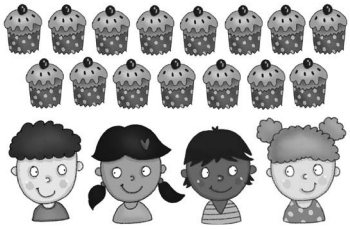

He gave 4 to his friends.

How many cakes were left?

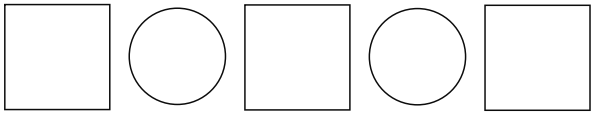

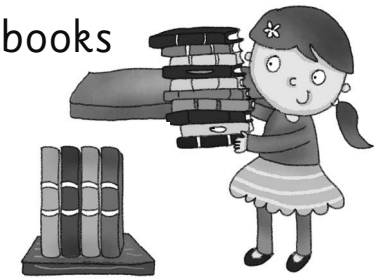

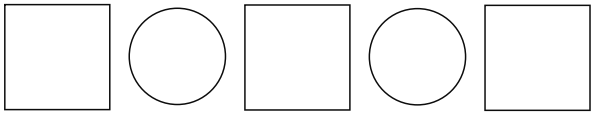

Maya put 10 books on the shelf.

Then she put 4 more on.

How many books altogether?

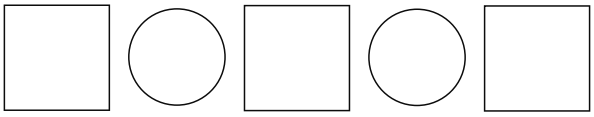

_____

_____

Teacher's notes

Children write the addition or subtraction calculation for each problem, then write and draw their own problem in the space provided.

© HarperCollins*Publishers* Ltd. 2014