Compare mass

1 Which object is heavier?

Tick your answer.

a)

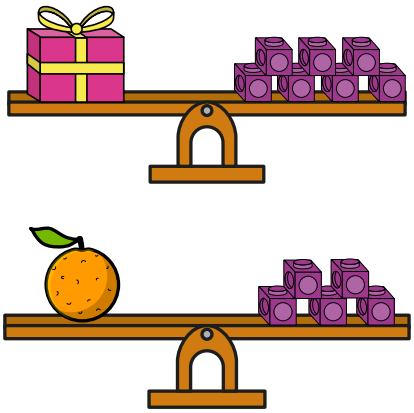

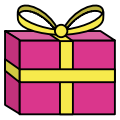

☐

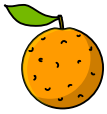

☐

b)

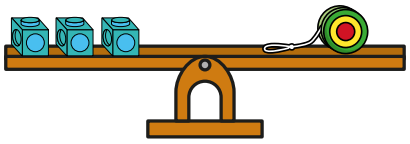

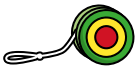

☐

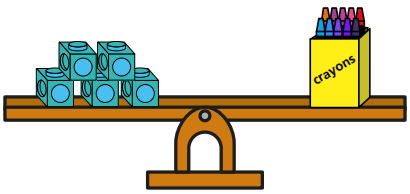

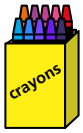

☐

c)

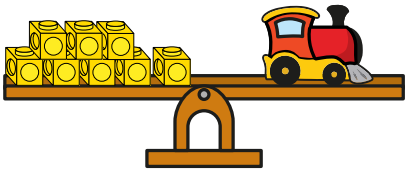

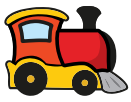

☐

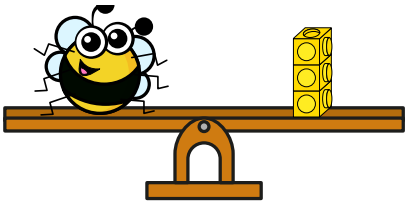

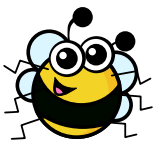

☐

2

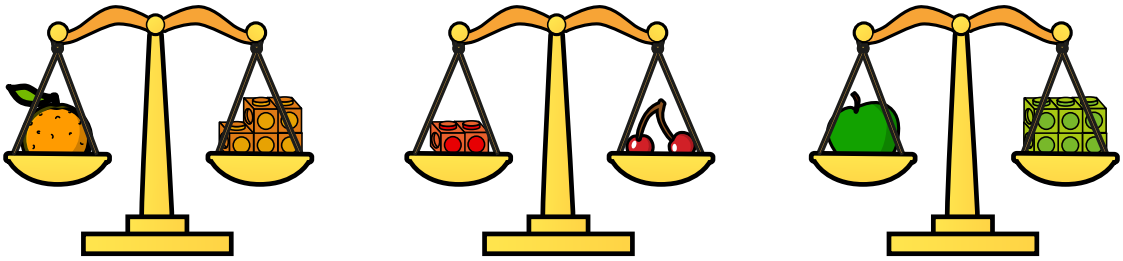

Look at the scales.

Choose a word to complete each sentence.

heavier lighter

a) The orange is _____ than the cherries.

b) The apple is _____ than the orange.

c) The cherries are _____ than the apple.

d) The apple is _____ than the cherries.

3

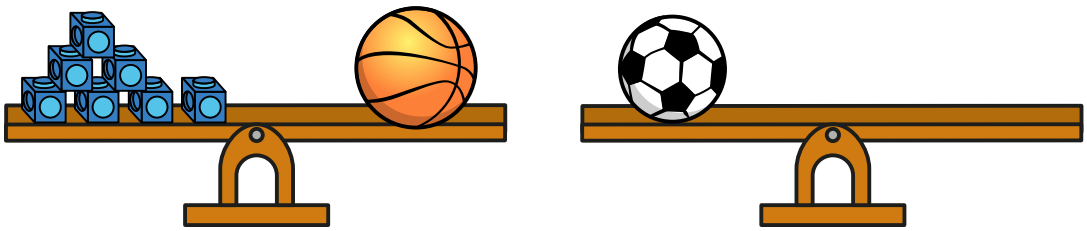

The basketball is heavier than the football.

Draw cubes to complete the scales.

Is there more than one answer?

© White Rose Maths 2019